What time is it?

1.

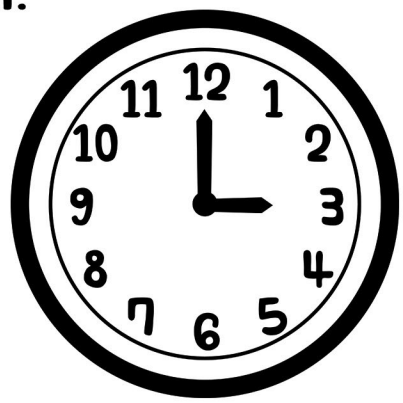

2.

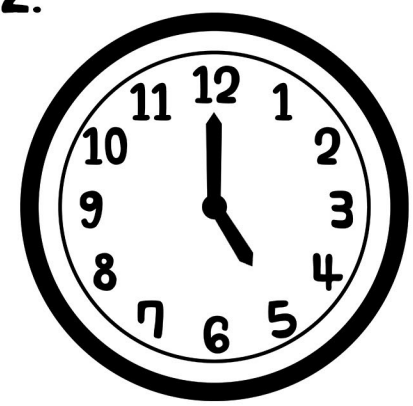

3.

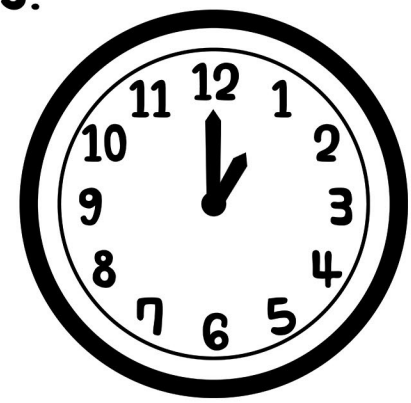

4.

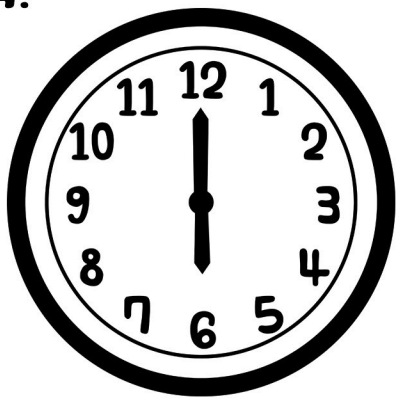

5.

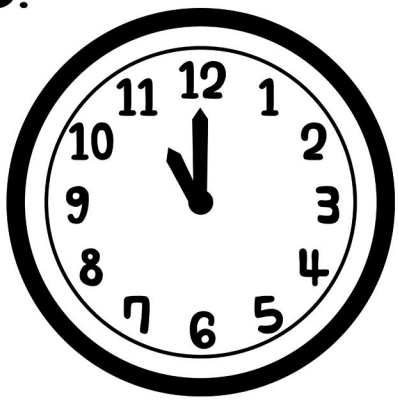

6.

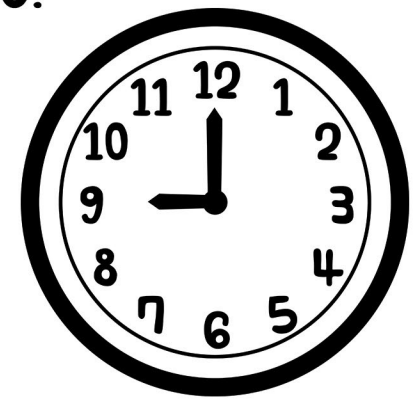

7.

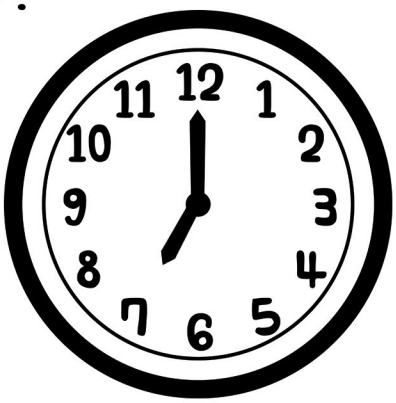

8.

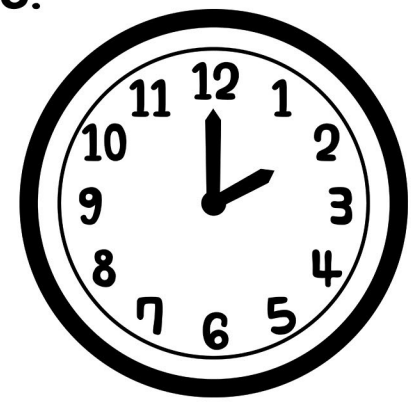

9.

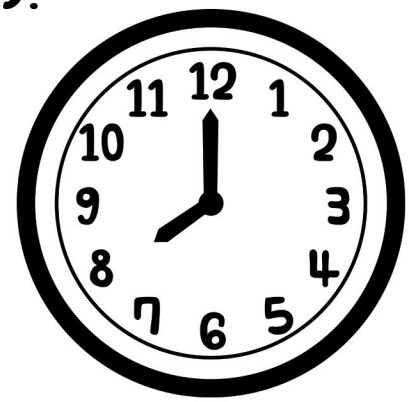

TrueAim
THE BLUE MANOR BLOG

What time is it?

10.

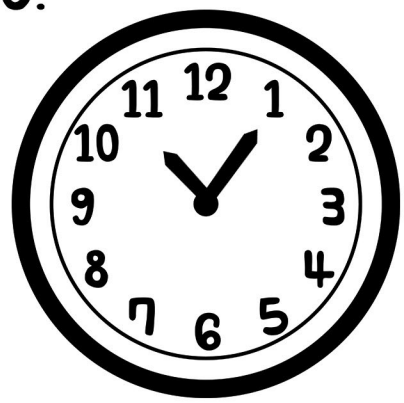

11.

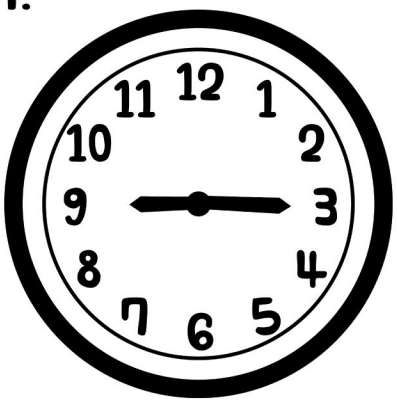

12.

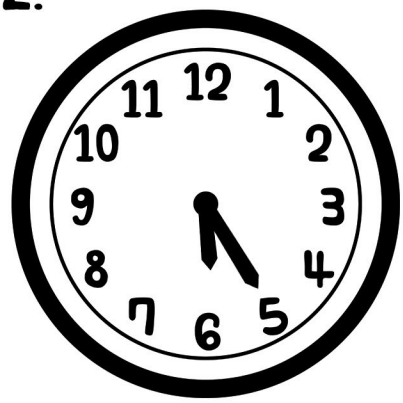

13.

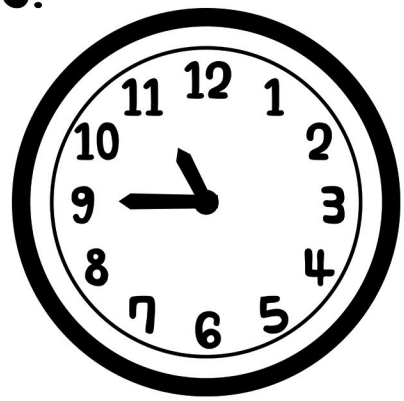

14.

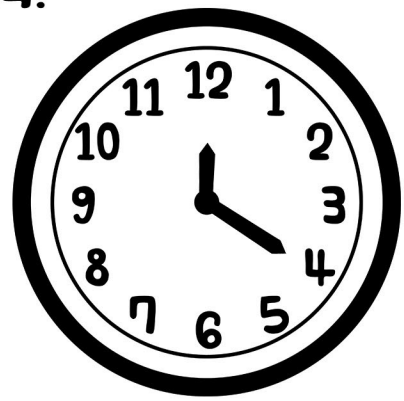

15.

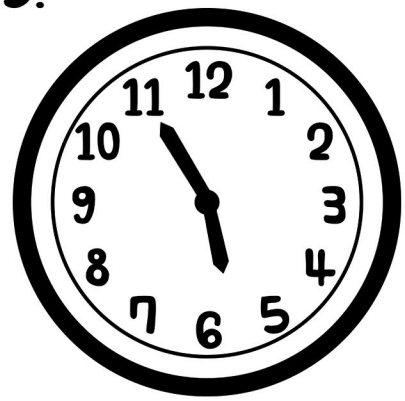

16.

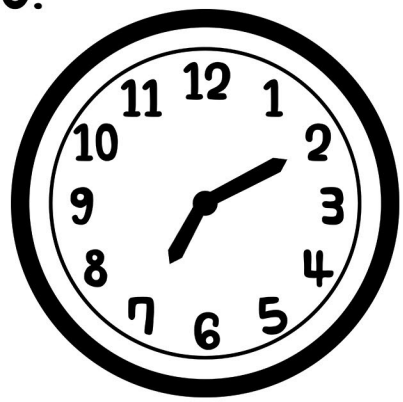

17.

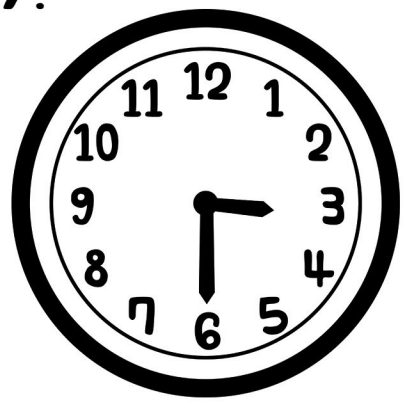

18.

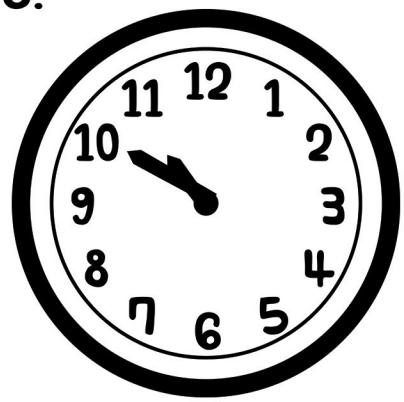

TrueAim
THE BLUE MANOR BLOG

Answers:

1. 3 o'clock
2. 5 o'clock
3. 1 o'clock
4. 6 o'clock
5. 11 o'clock
6. 9 o'clock
7. 7 o'clock
8. 2 o'clock
9. 8 o'clock
10. 10:05
11. 9:15
12. 6:25
13. 11:45
14. 12:20
15. 5:55
16. 7:10
17. 3:30
18. 10:50